CALVERT™ PUBLICATIONS

1st grade | Unit 5

MATH

COLUMN ADDITION AND ESTIMATION
MATH 105

Introduction |1

1. **Columnar Addition** 2
   Adding Three Numbers |5 — Self Test 1 |8

2. **Number Order** 9
   Self Test 2 |16

3. **Fractions** 17
   Time to Half-Hour |19 — Self Test 3 |24

4. **Ordinal Numbers** 25
   Charts |27 — Self Test 4 |29

5. **Number Line** 30
   Patterns and Estimation |32 — Self Test 5 |34

Test |**Pullout**

CALVERT™ PUBLICATIONS

804 N. 2nd Ave. E.
Rock Rapids, IA 51246-1759

© 2019 Glynlyon, Inc. All rights reserved.

Author:
Carol Bauler, B.A.

Editor:
Alan Christopherson, M.S.

Media Credits:
Page 1: © wenchiawang, iStock, Thinkstock;
23: © Volha Hlinskaya, iStock, Thinkstock;
32: © Ashva73, iStock, Thinkstock.

Learn with our friends!

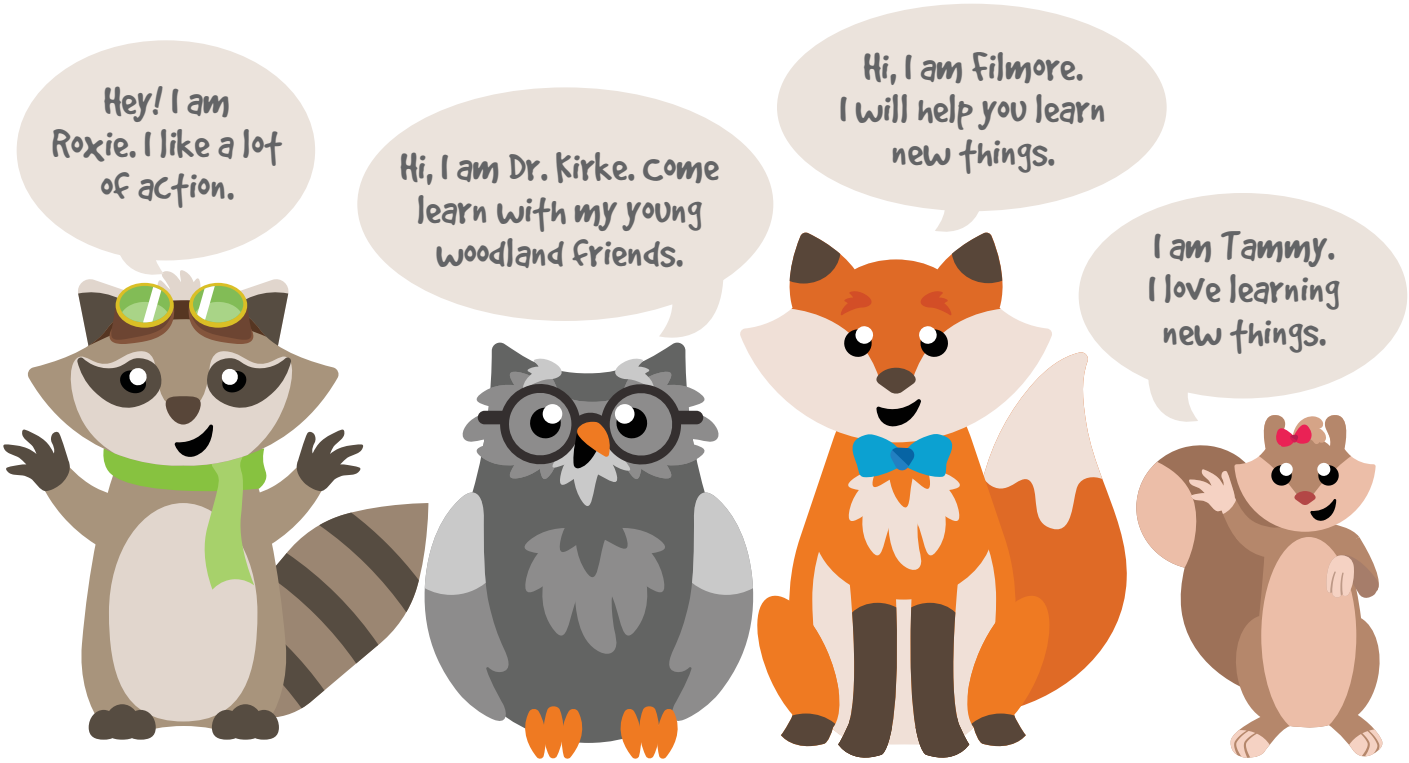

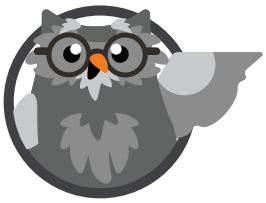

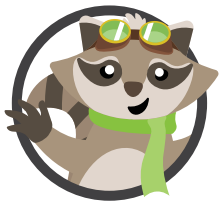

When you see me, I will help your teacher explain the exciting things you are expected to do.

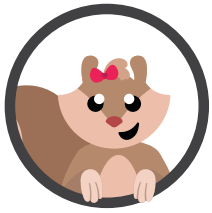

When you do actions with me, you will learn how to write, draw, match words, read, and much more.

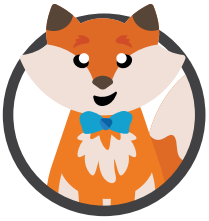

You and I will learn about matching words, listening, drawing, and other fun things in your lessons.

Follow me and I will show you new, exciting truths that will help you learn and understand what you study. Let's learn!

COLUMN ADDITION AND ESTIMATION

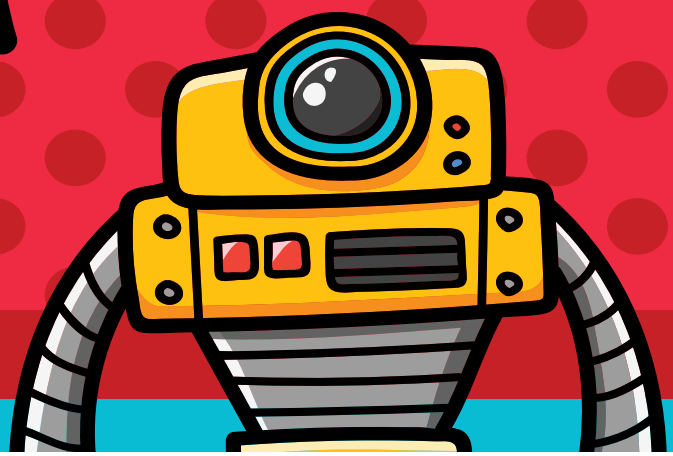

Objectives

Read these objectives. They will tell what you will be able to do when you have finished this workbook.

1. I can add three numbers in columns.
2. I can write fractions for $\frac{1}{2}$ and $\frac{1}{4}$.
3. I can tell time to the half-hour.
4. I can say ordinal numbers.
5. I can make a chart.
6. I can estimate an answer.

My name is

1. COLUMNAR ADDITION

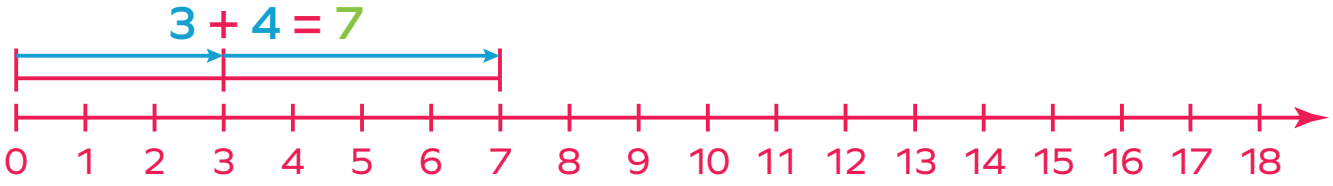

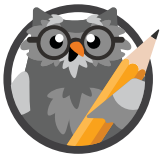

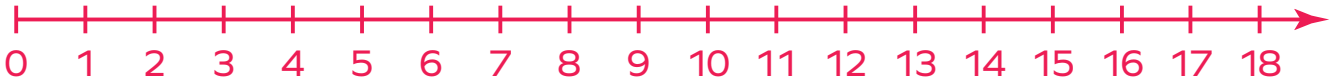

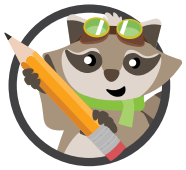

Write the number in the ☐.

9 + 1 = ☐	6 + 6 = ☐	4 + 7 = ☐	8 + 2 = ☐	9 + 2 = ☐	8 + 4 = ☐
3 + 8 = ☐	6 + 4 = ☐	4 + 8 = ☐	3 + 7 = ☐	9 + 3 = ☐	6 + 6 = ☐
7 + 5 = ☐	8 + 3 = ☐	5 + 5 = ☐	3 + 9 = ☐	7 + 3 = ☐	5 + 6 = ☐
8 + 4 = ☐	2 + 9 = ☐	4 + 6 = ☐	6 + 5 = ☐	1 + 9 = ☐	7 + 4 = ☐
3 + 7 = ☐	7 + 5 = ☐	9 + 2 = ☐	5 + 5 = ☐	3 + 8 = ☐	9 + 3 = ☐

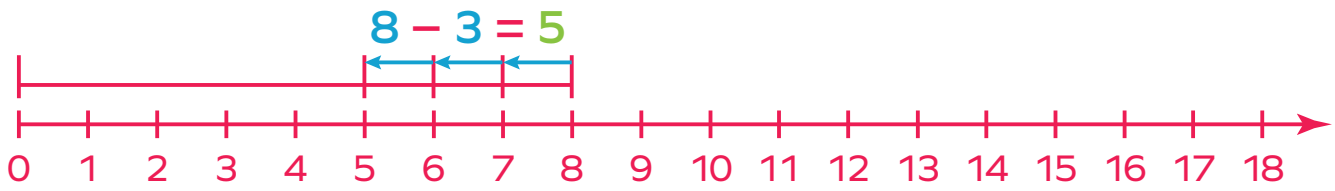

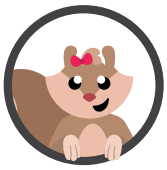

Write the number in the ☐.

8 + 6 = ☐	7 + 7 = ☐	6 + 9 = ☐	5 + 9 = ☐	9 + 4 = ☐	7 + 9 = ☐
4 + 9 = ☐	8 + 5 = ☐	9 + 6 = ☐	8 + 7 = ☐	7 + 6 = ☐	9 + 8 = ☐
9 + 9 = ☐	6 + 7 = ☐	8 + 8 = ☐	9 + 7 = ☐	8 + 9 = ☐	7 + 7 = ☐
7 + 8 = ☐	9 + 5 = ☐	6 + 8 = ☐	4 + 9 = ☐	5 + 8 = ☐	8 + 9 = ☐
9 + 4 = ☐	6 + 9 = ☐	7 + 6 = ☐	8 + 8 = ☐	9 + 6 = ☐	8 + 5 = ☐
9 + 9 = ☐	7 + 8 = ☐	6 + 7 = ☐	5 + 9 = ☐	6 + 8 = ☐	7 + 9 = ☐

Write the number in the ☐.

8 − 7 = ☐	5 − 2 = ☐	8 − 3 = ☐	6 − 4 = ☐	7 − 2 = ☐	9 − 6 = ☐
9 − 9 = ☐	9 − 7 = ☐	4 − 3 = ☐	4 − 2 = ☐	7 − 4 = ☐	9 − 1 = ☐
6 − 1 = ☐	7 − 3 = ☐	2 − 1 = ☐	4 − 1 = ☐	6 − 3 = ☐	8 − 2 = ☐
7 − 0 = ☐	3 − 2 = ☐	5 − 5 = ☐	1 − 1 = ☐	7 − 6 = ☐	9 − 5 = ☐

Adding Three Numbers

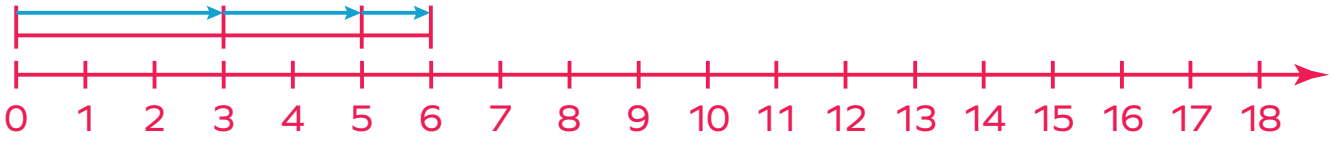

3 + 2 + 1 = 6

Add down.

$$\begin{array}{r} 3 \\ 2 \\ +\ 1 \\ \hline \boxed{6} \end{array} \quad \rangle\ 5$$

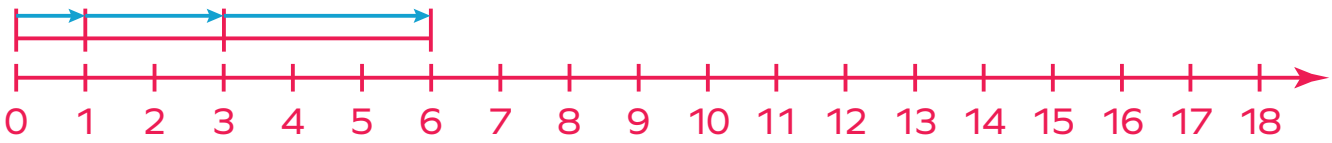

1 + 2 + 3 = 6

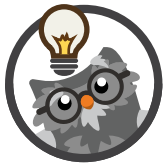

Add up.

$$\begin{array}{r} \boxed{6} \\ 3 \\ 2 \\ +\ 1 \\ \hline \end{array} \quad \rangle\ 3$$

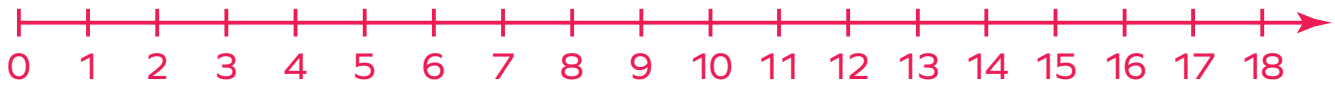

Add the numbers down and up.

8					
1	4	2	3	2	2
5	1	2	3	1	4
+ 2	+ 2	+ 1	+ 1	+ 5	+ 4
8					

Add the numbers down and up.

1 2 + 2	4 1 + 3	2 3 + 1	1 6 + 2	3 1 + 2	4 4 + 2

7 2 + 1	5 3 + 2	2 4 + 1	2 1 + 2	1 2 + 3	4 3 + 1

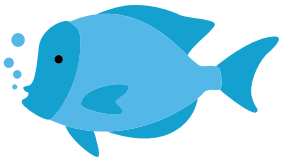

There are 3 blue fish, 2 orange fish, and 4 red fish in a fish tank. How many fish are there in all?

+

A student drew 1 triangle, 5 squares, and 4 circles on a piece of paper. How many shapes did the student draw altogether?

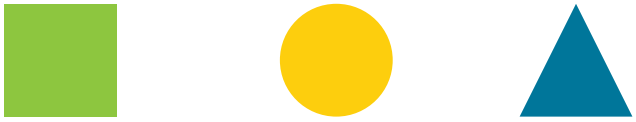

+

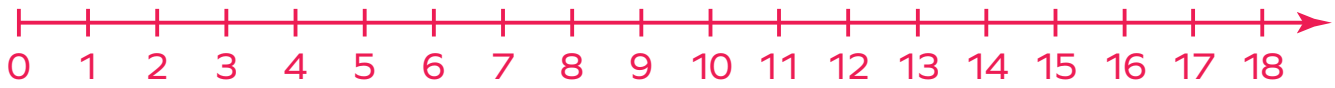

Add the numbers down and up.

11		
8	6	
	2	**5**
	+ 3	
11		

___	5	
	5	___
	+ 3	

___	9	
	1	___
	+ 0	

___	3	
	6	___
	+ 4	

___	1	
	8	___
	+ 4	

___	2	
	6	___
	+ 3	

___	8	
	3	___
	+ 2	

___	6	
	2	___
	+ 6	

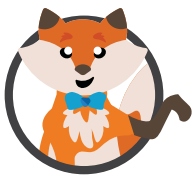

Before you take the Self Test, study what you have read and done. The Self Test will check what you remember.

SELF TEST 1

Each answer = 1 point

Add down and up.

4	4	6	5	2	1
2	3	5	5	6	0
+ 1	+ 1	+ 1	+ 3	+ 3	+ 9

Ralph went to the zoo and saw 4 tigers, 6 elephants, and 5 zebras. How many total animals did he see?

_____ animals

+

Write the numbers in the number sentence.

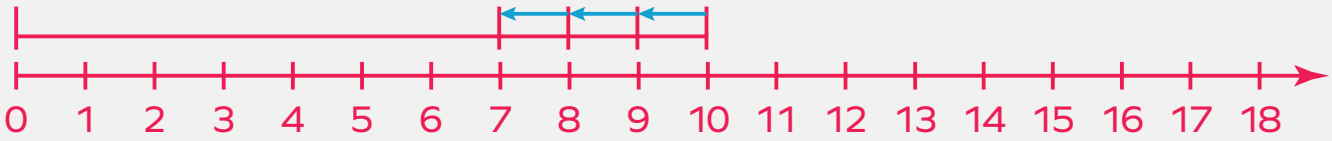

_____ – _____ = _____

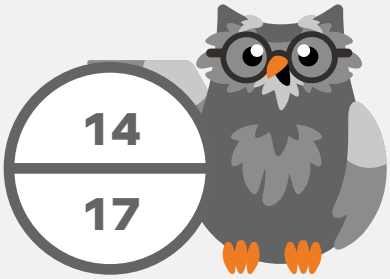

Teacher Check

_____

Initial Date

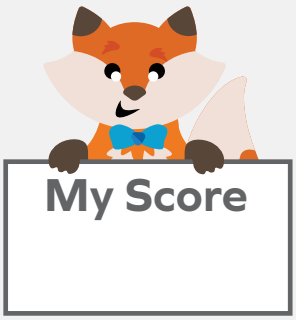

CALVERT™
PUBLICATIONS

804 N. 2nd Ave. E.
Rock Rapids, IA 51246-1759

877-878-8045
www.calverteducation.com

CM0105 – Jun '19 Printing

ISBN 978-0-7403-3905-9

9 780740 339059