2.

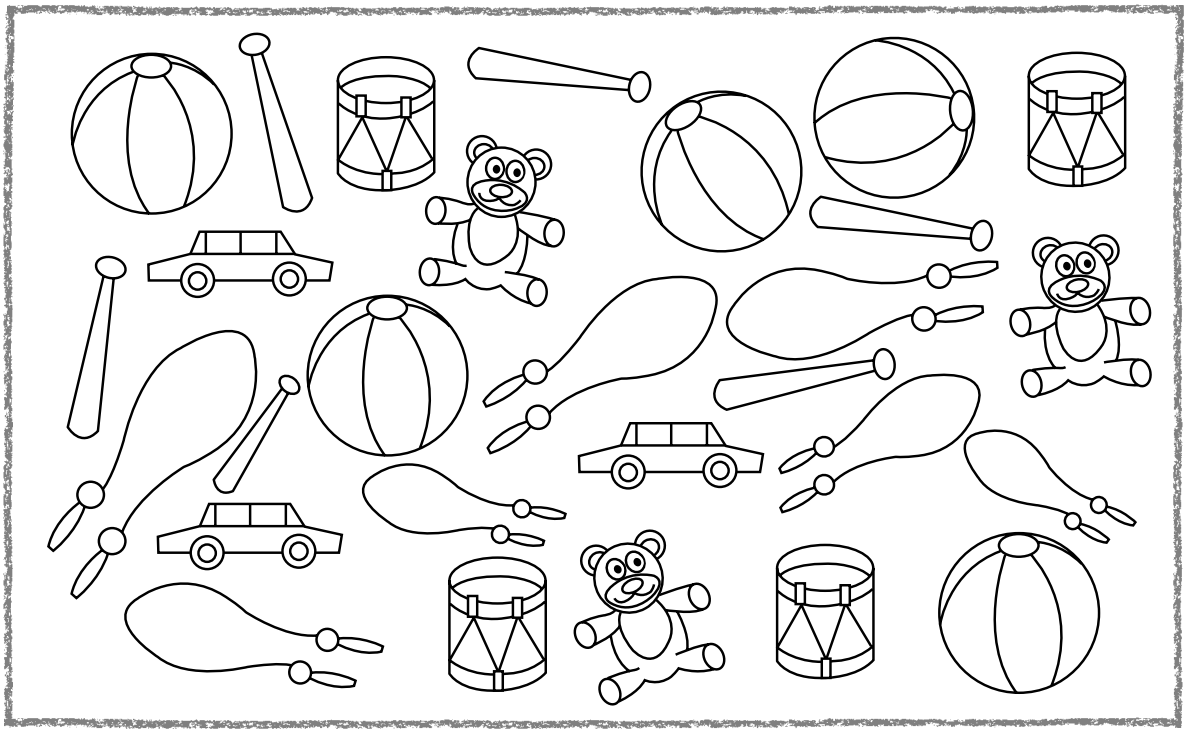

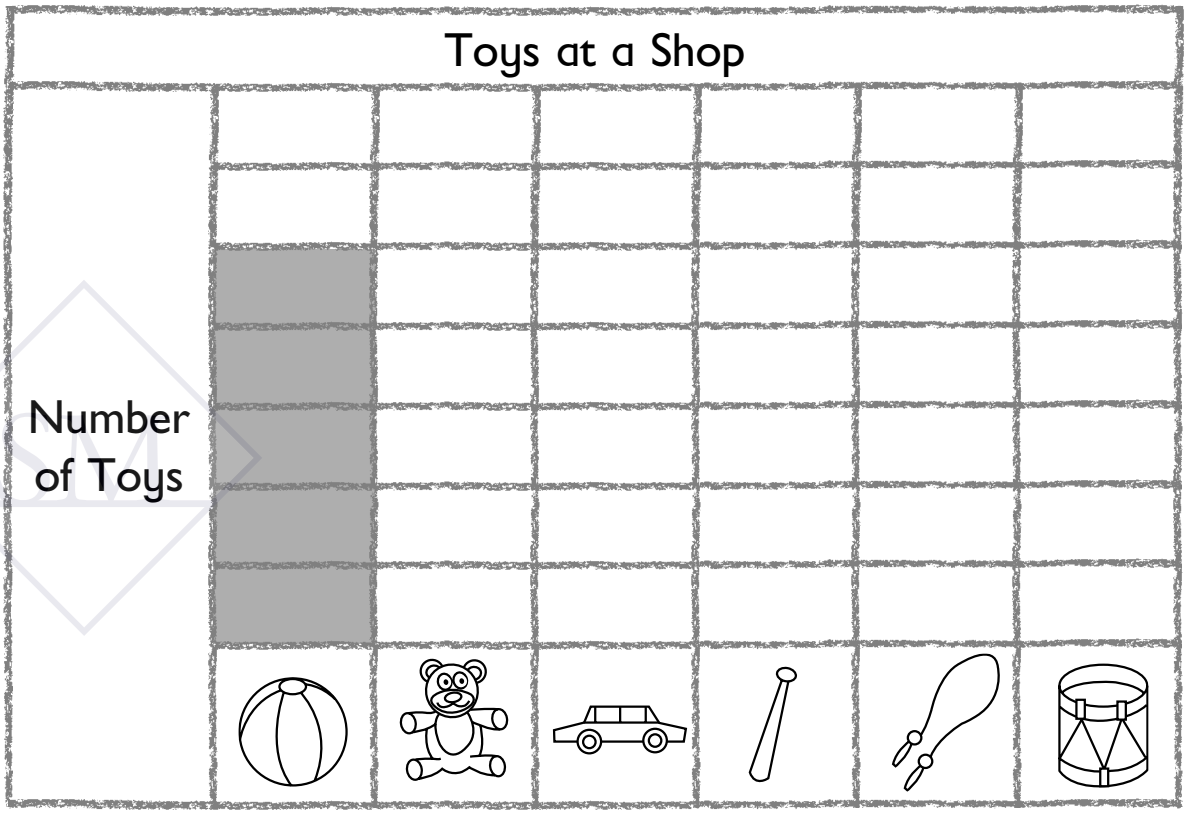

The picture shows the toys in a shop.
Count each type of toy and complete the graph below.

EXERCISE 1

1. Write the answers.

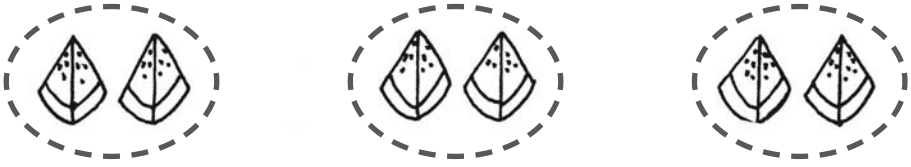

2 + 2 + 2 =

3 twos =

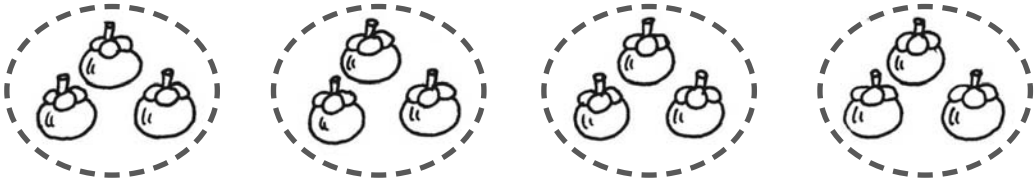

3 + 3 + 3 + 3 =

4 threes =

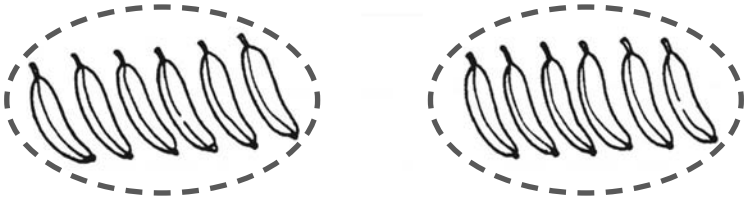

6 + 6 =

2 sixes =

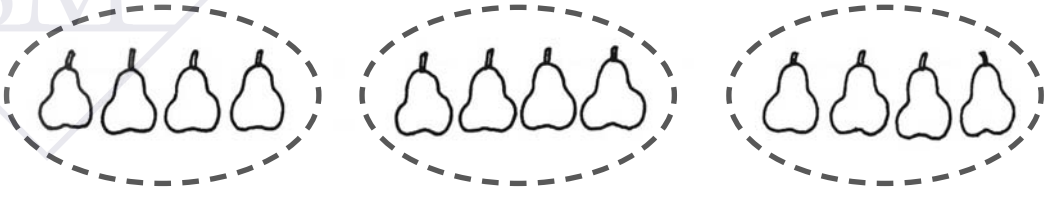

4 + 4 + 4 =

3 fours =

EXERCISE 20

1. Subtract.

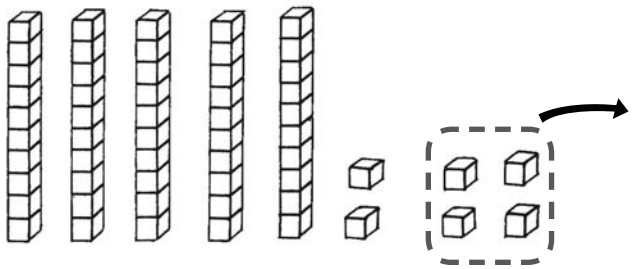

56 – 4 =

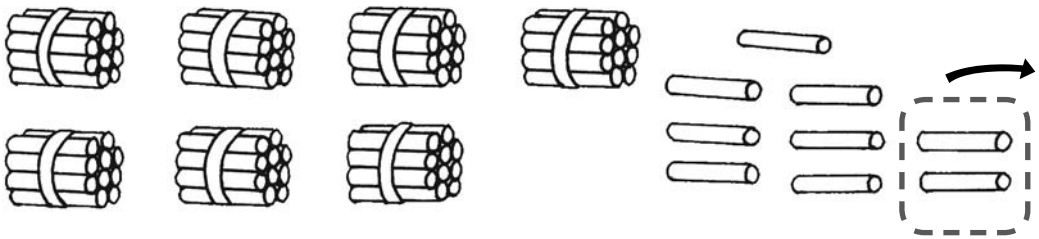

79 – 2 =

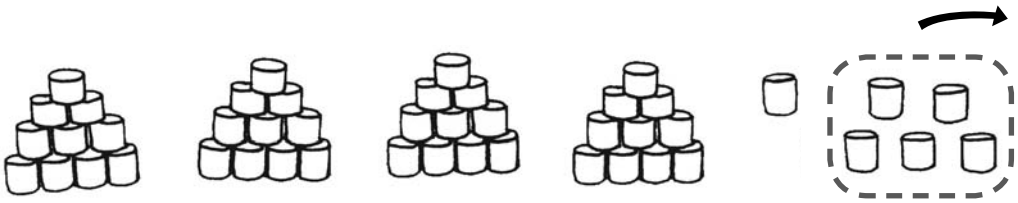

46 – 5 =

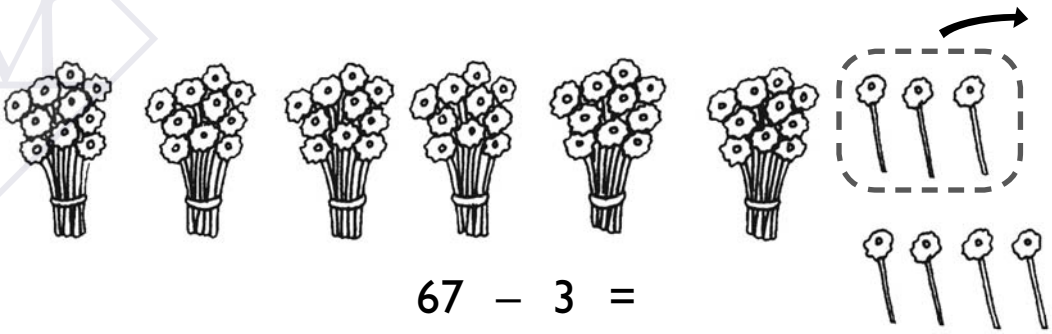

67 – 3 =