5. Complete the addition sentences.

(a)

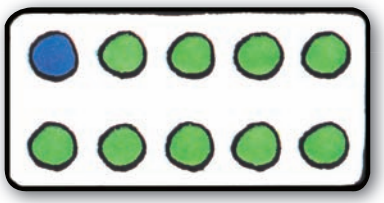

1 + ☐ = 10

(b)

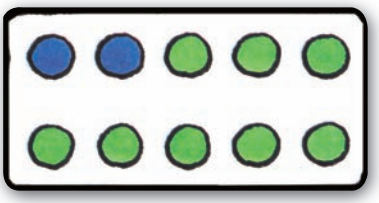

2 + ☐ = 10

(c)

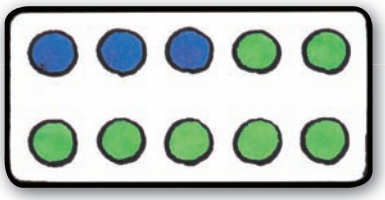

3 + ☐ = 10

(d)

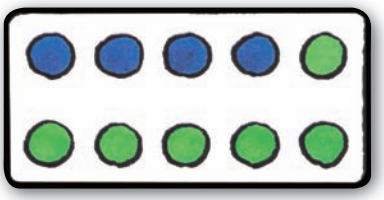

4 + ☐ = 10

(e) 5 + ☐ = 10

(f) 6 + ☐ = 10

(g) 7 + ☐ = 10

(h) 8 + ☐ = 10

(i) 9 + ☐ = 10

(j) 10 + ☐ = 10

SM

6.

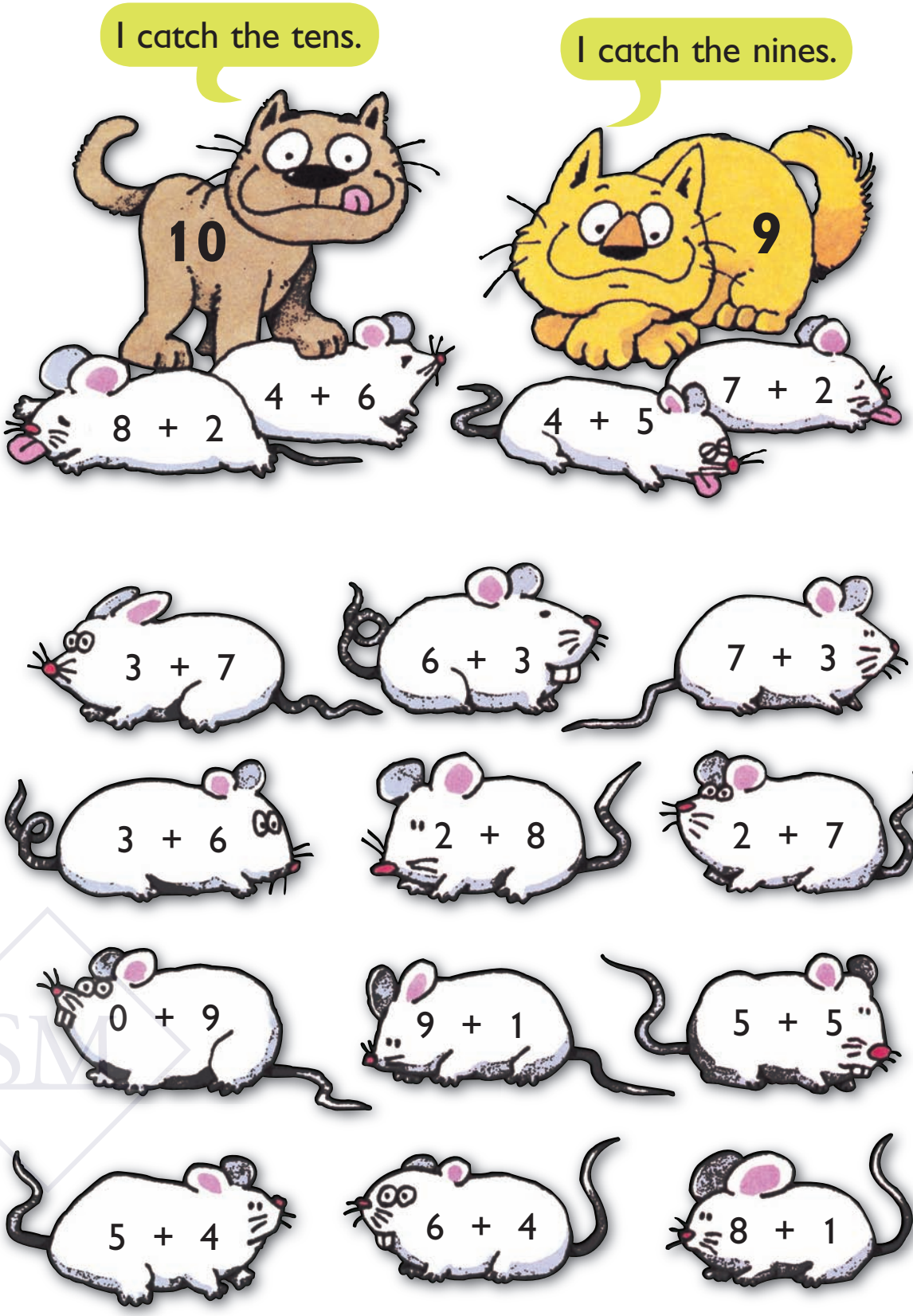

Which rats will each cat catch?

Exercise 8, page 40

3.

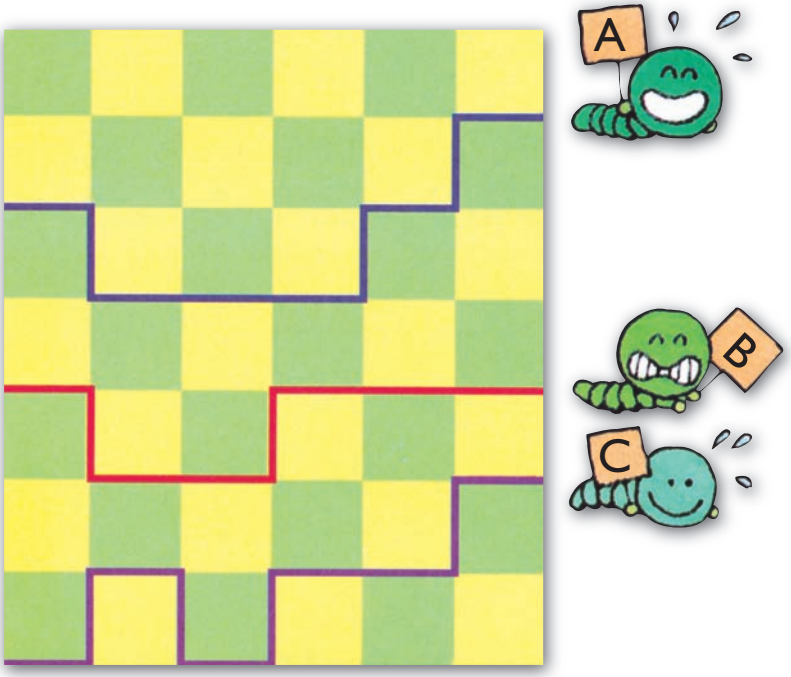

Which worm takes the longest path?

Which worm takes the shortest path?

4.

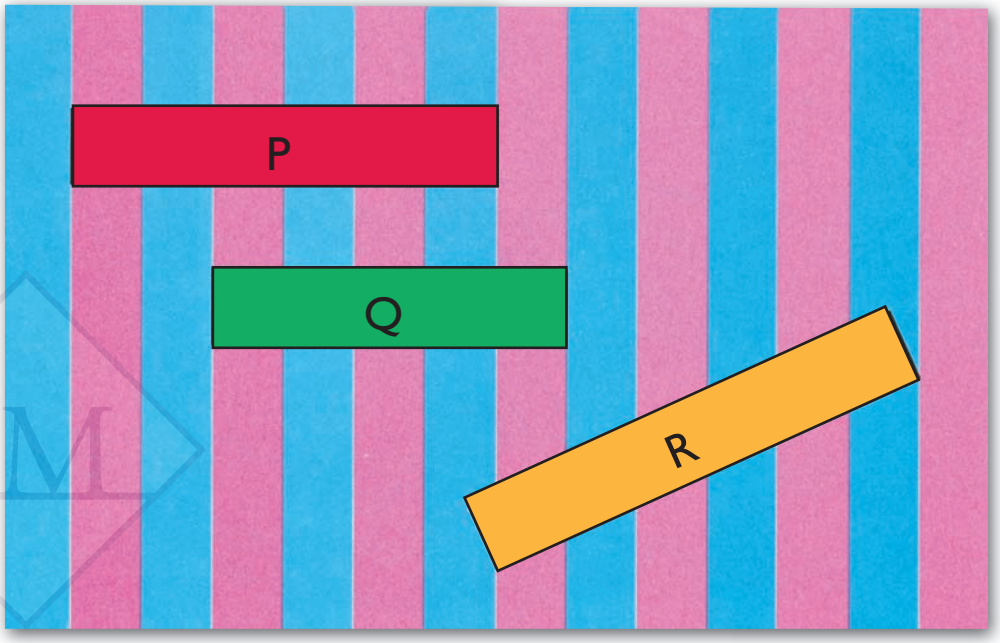

Which tape is the longest?

Which tape is the shortest?

Exercises 1 and 2, pages 150-153