Activity

4

More or fewer? Circle the word.

There are more / fewer 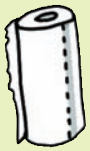 than 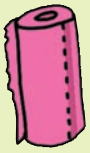 .

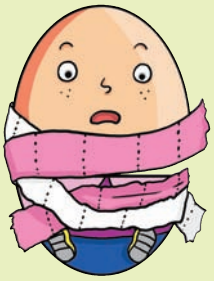

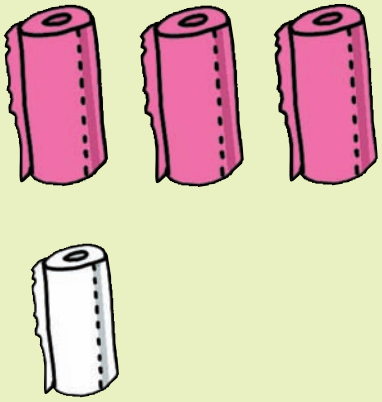

There are more / fewer 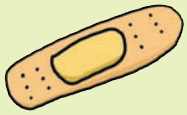 than 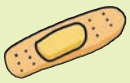 .

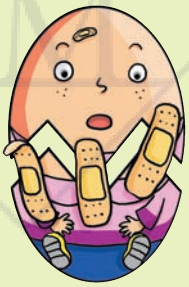

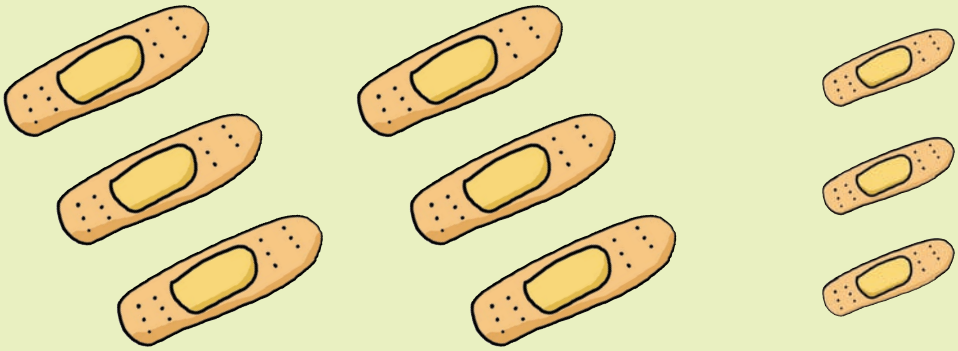

Count the bags.

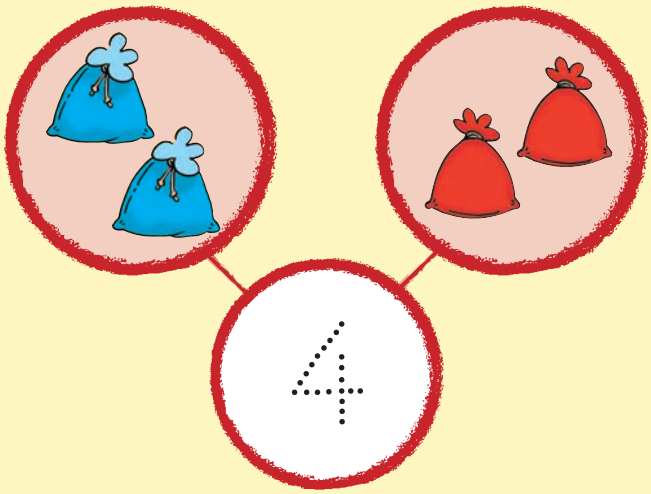

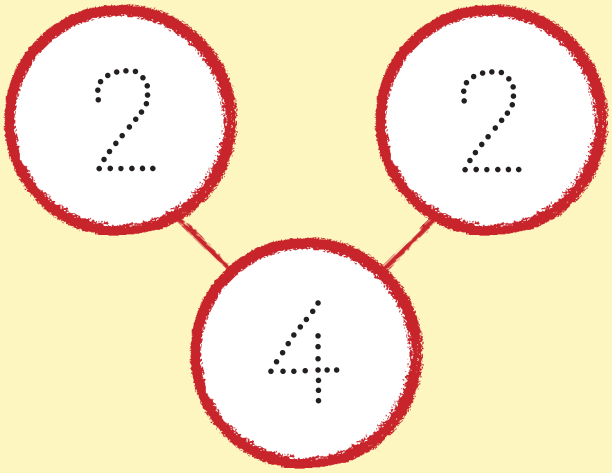

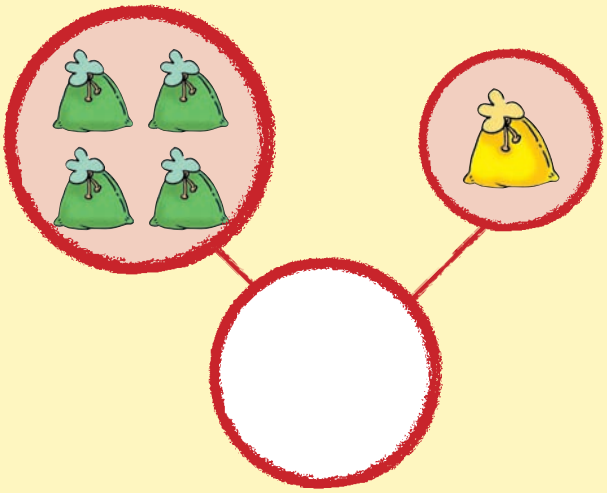

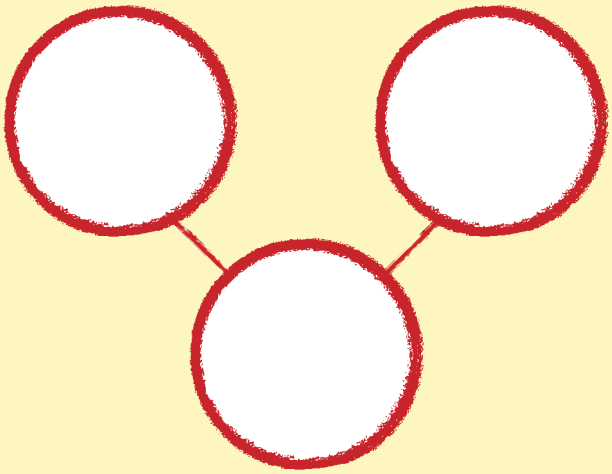

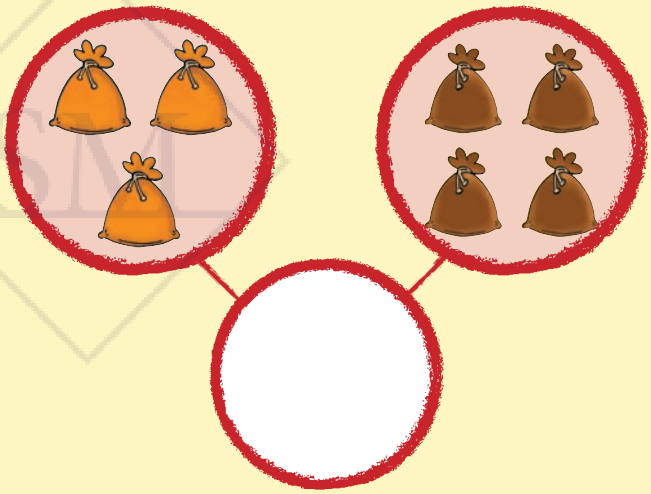

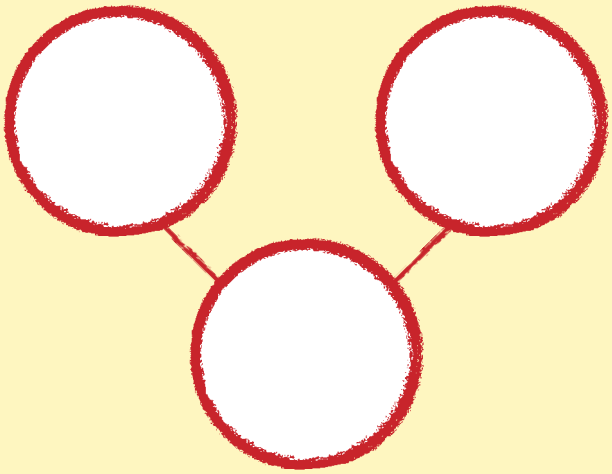

Write the numbers.

Activity

2

Pay for the things. Paste the cutouts.

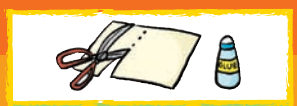

Cutouts: Pages 147 and 149

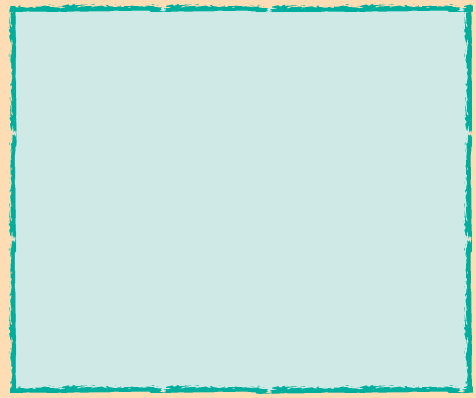

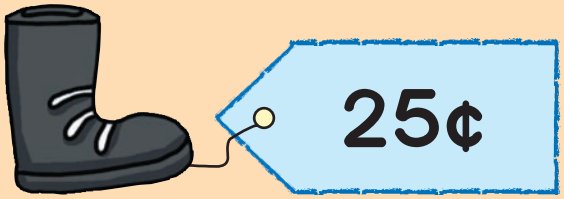

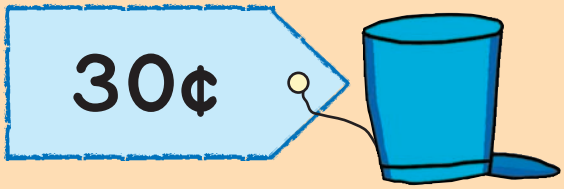

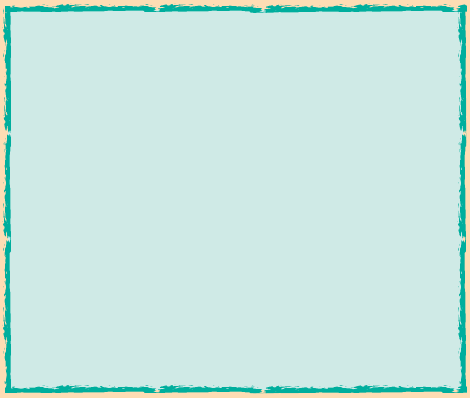

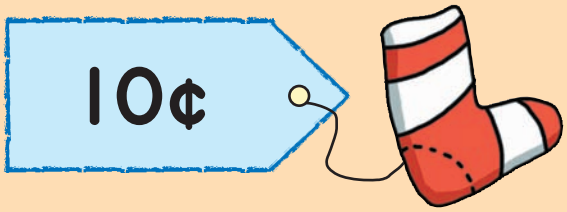

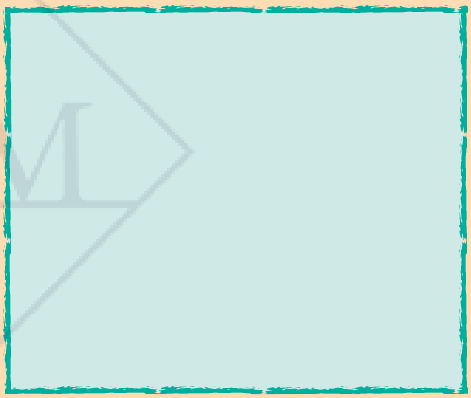

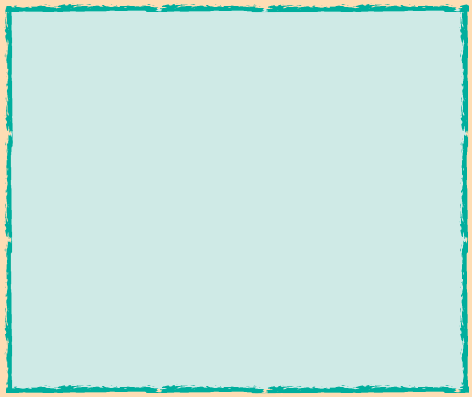

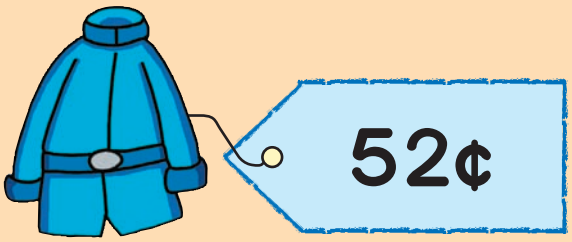

SM