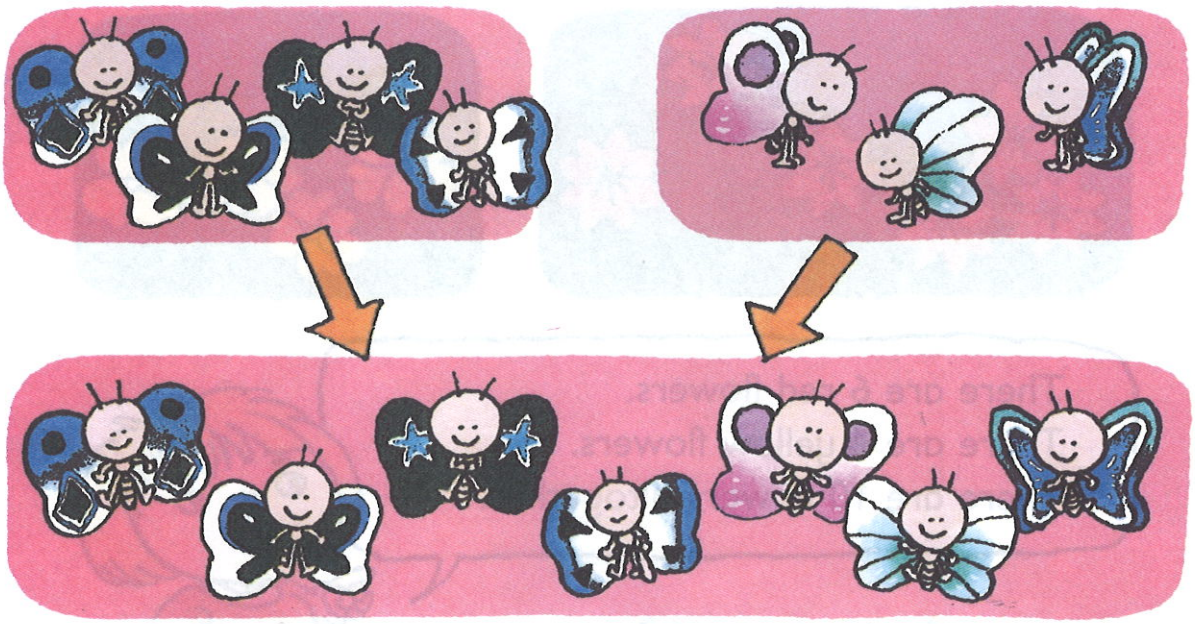

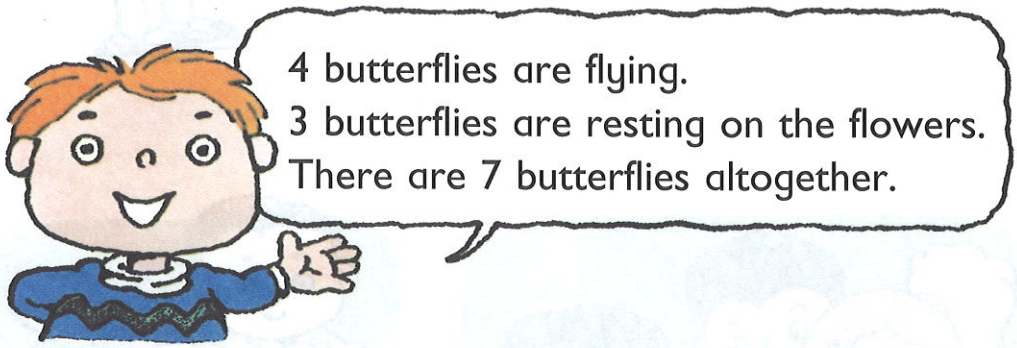

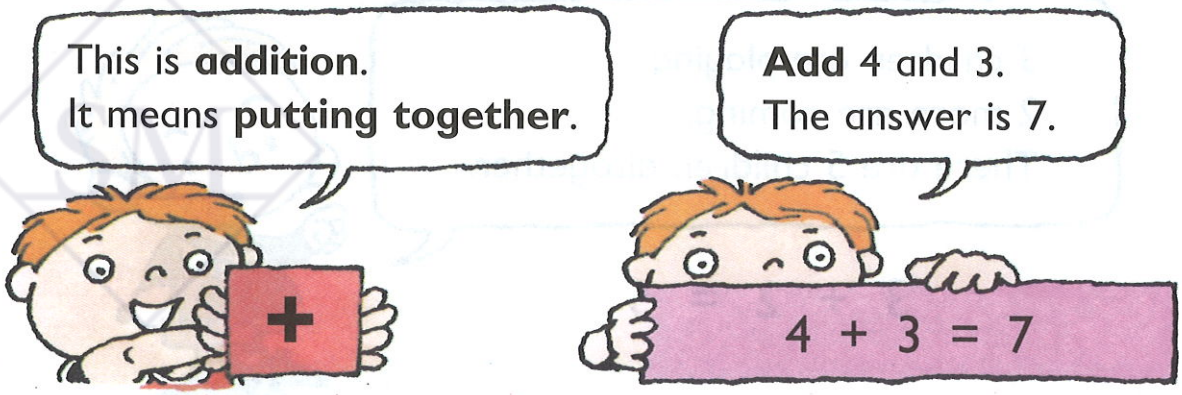

We write the number sentence:

4 + 3 = 7

5.

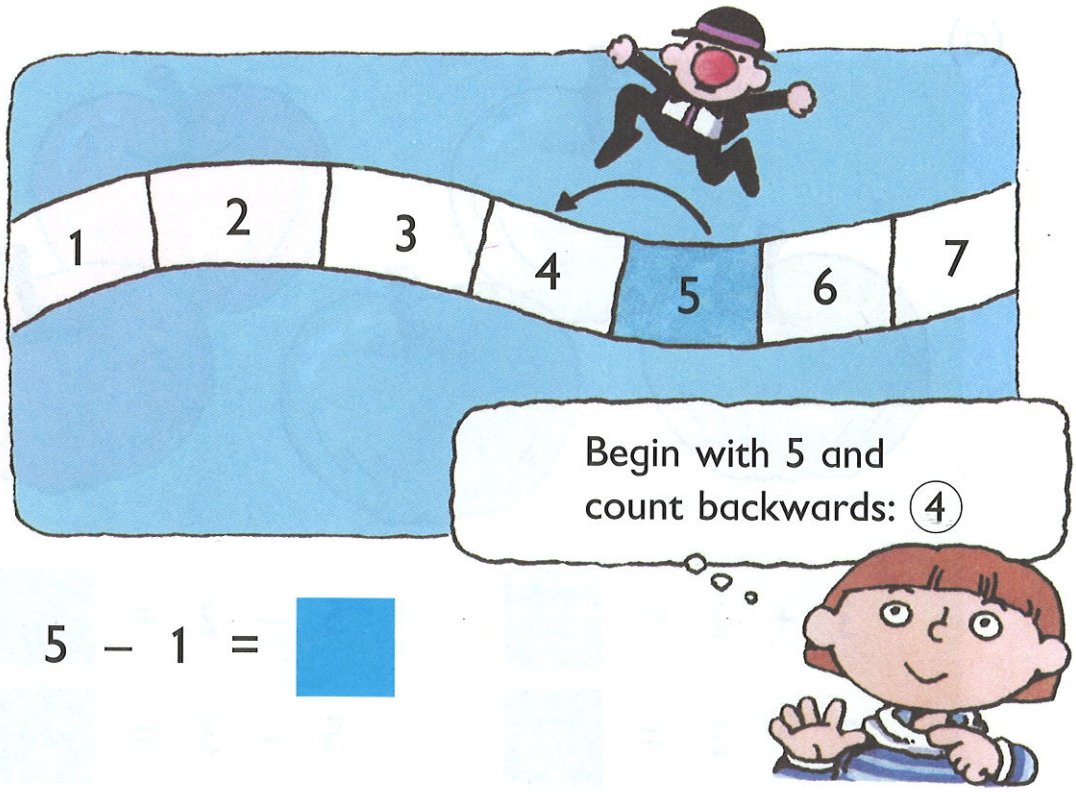

Subtract 1 from 5.

5 – 1 = ☐

6.

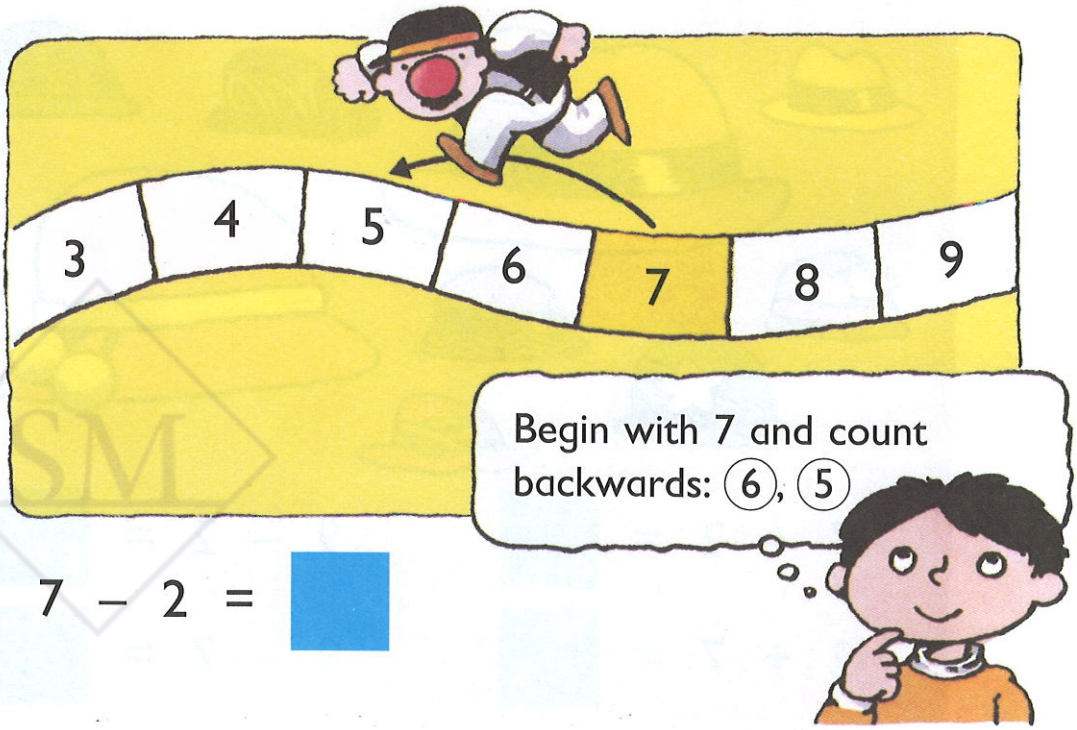

Subtract 2 from 7.

7 – 2 = ☐

(b)

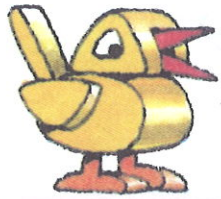

I group them by size.

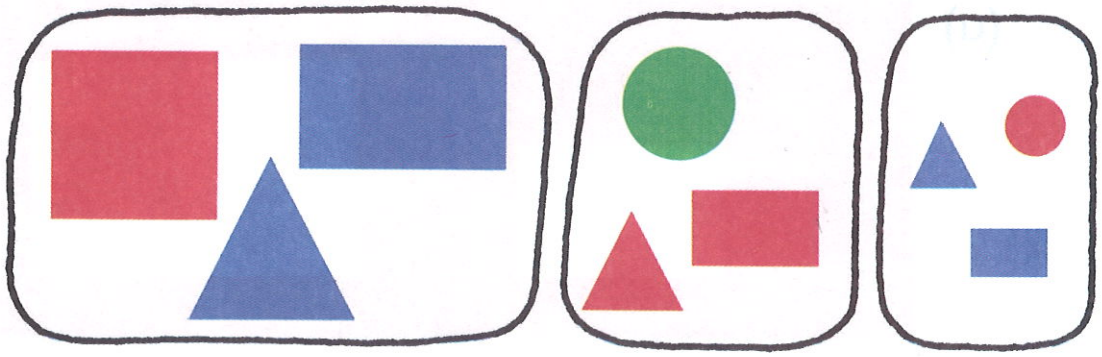

Which group does each of these belong to?

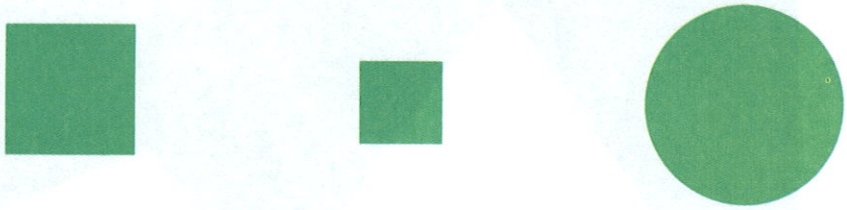

(c)

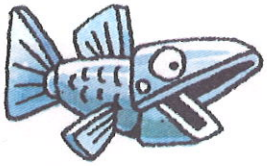

I group them by color.

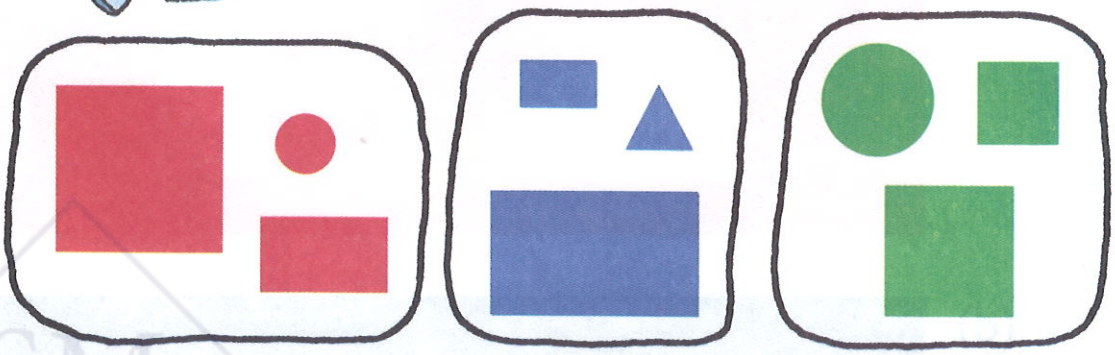

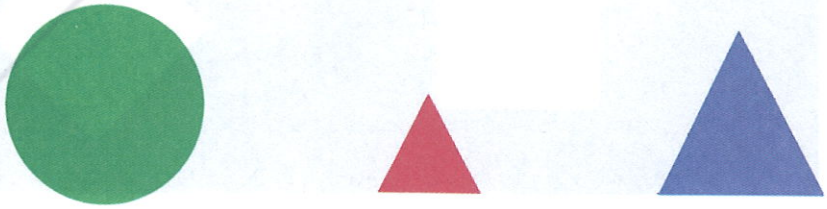

Which group does each of these belong to?