Horizons

Math

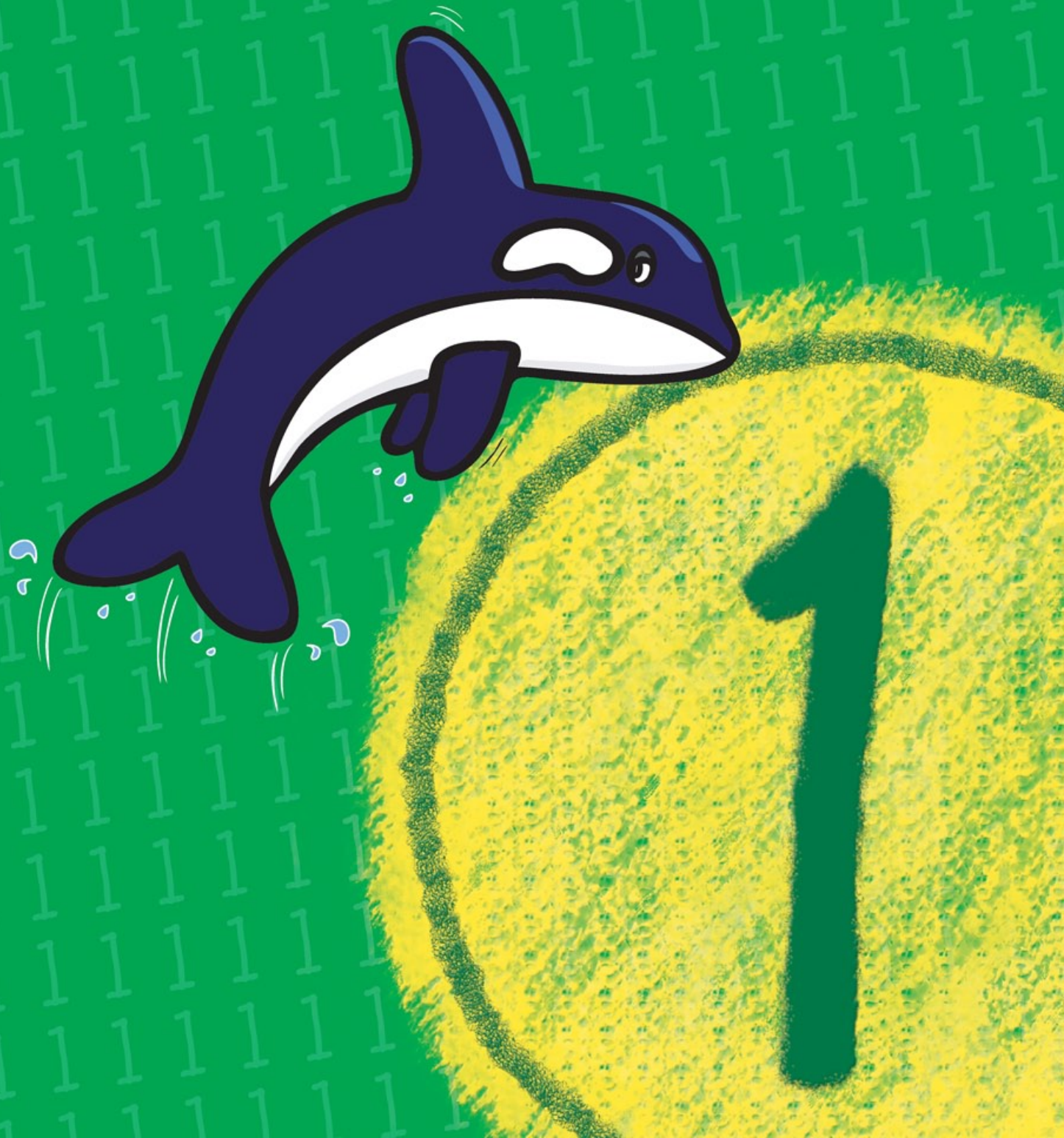

NUMBERS

1 Trace the numbers.

0 1 2 3 4 5 6 7 8 9

2 Write numbers 0–9.

3 Write in the missing numbers on the number line.

0 ___ 2 ___ ___ 5 ___ 7 ___ 9

___ ___ ___ 3 ___ ___ 6 ___ 8 ___

___ ___ ___ ___ ___ ___ ___ ___ ___ ___

4 Connect the dots.

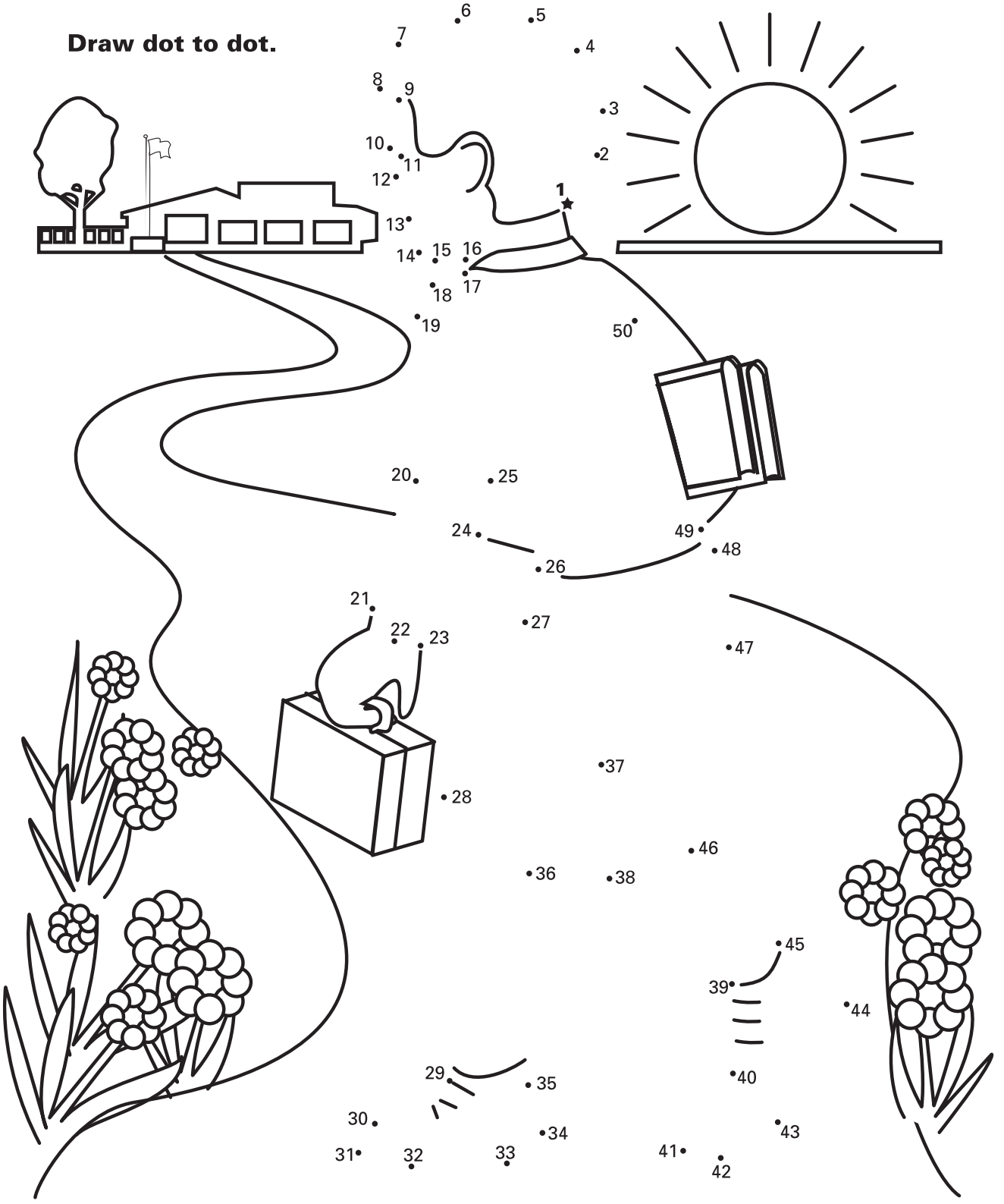

Draw dot to dot.

NUMBER ORDER – ORDINAL NUMBERS

1

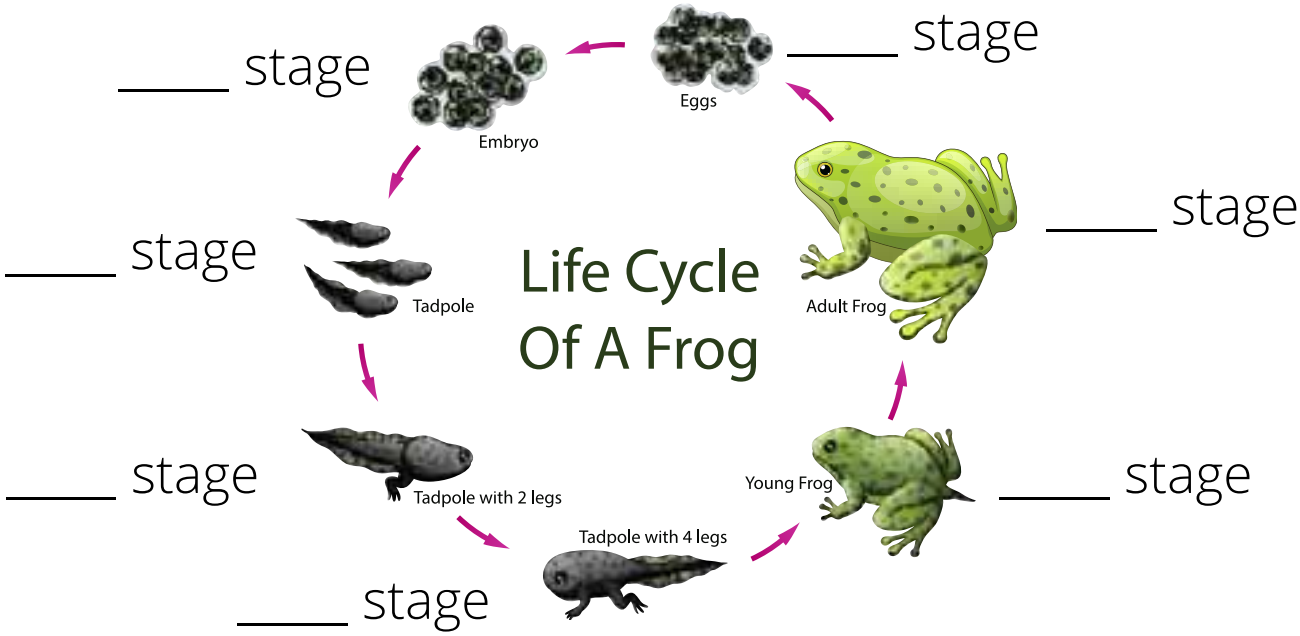

We use numbers to put things in order. Use ordinal numbers to label the stages in the life cycle of a frog beginning with the eggs.

2

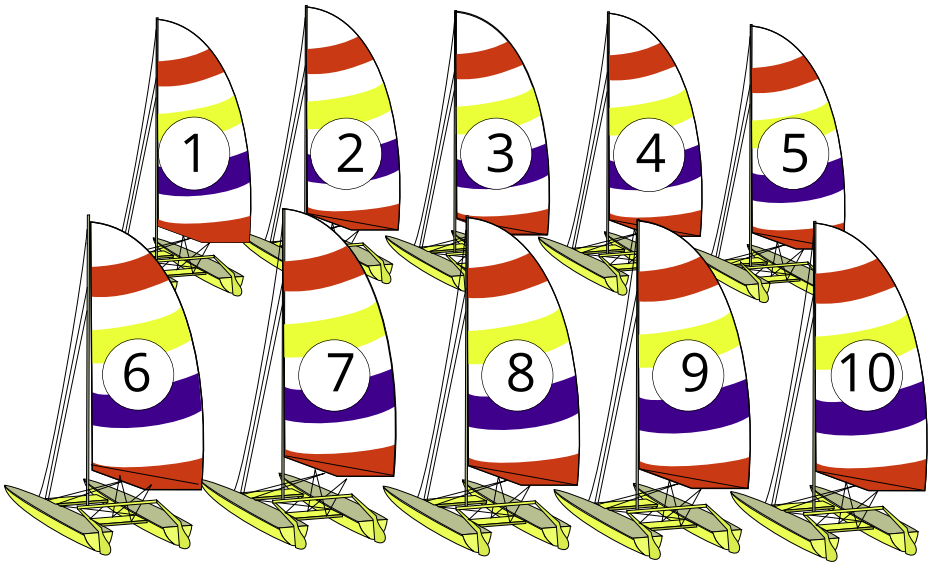

Look at the numbers on the sailboats. These numbers show order. Count the sailboats.

3 **Put an X on the first (1) sailboat. Circle the fifth (5) sailboat.**

4

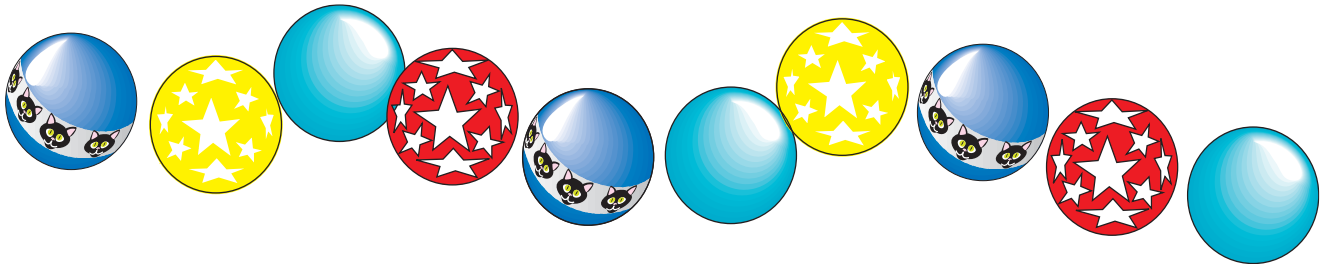

Count the balls. Put an X on the third (3) ball. Circle the eighth (8) ball.

5

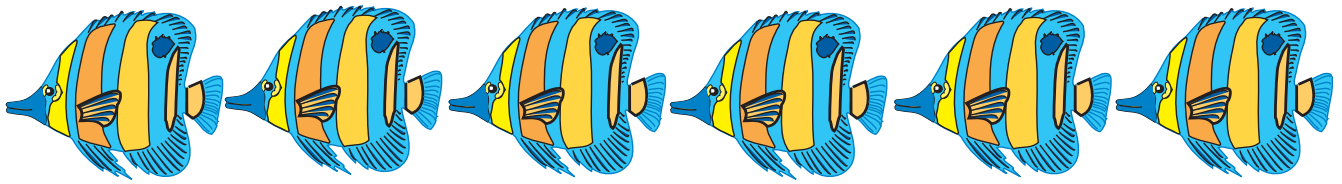

Count the fish. Put an X on the second (2) fish.

6 **Write the missing numbers.**

0 ___ ___ 3 ___ ___ ___ 7 ___ ___

___ 1 ___ ___ ___ ___ 6 ___ ___ ___

7 **Write the numbers in order.**

8 5 7 6

___ ___ ___ ___

4 6 3 5

___ ___ ___ ___

SETS

1 **Write the numbers 0–9.**

2 **Draw a set of 5 X's.**

Draw a set of 10 circles.

3 **Write the missing numbers by 1's.**

1	___	___	4	___	6	7
8	___	10	___	12	13	___
15	___	___	18	___	20	___

4

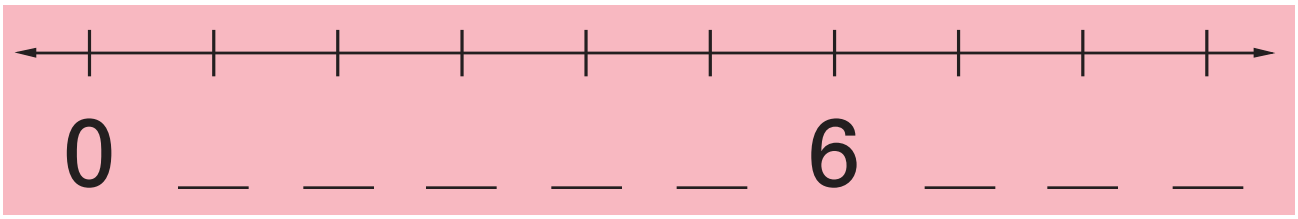

Write the missing numbers on the number line.

5

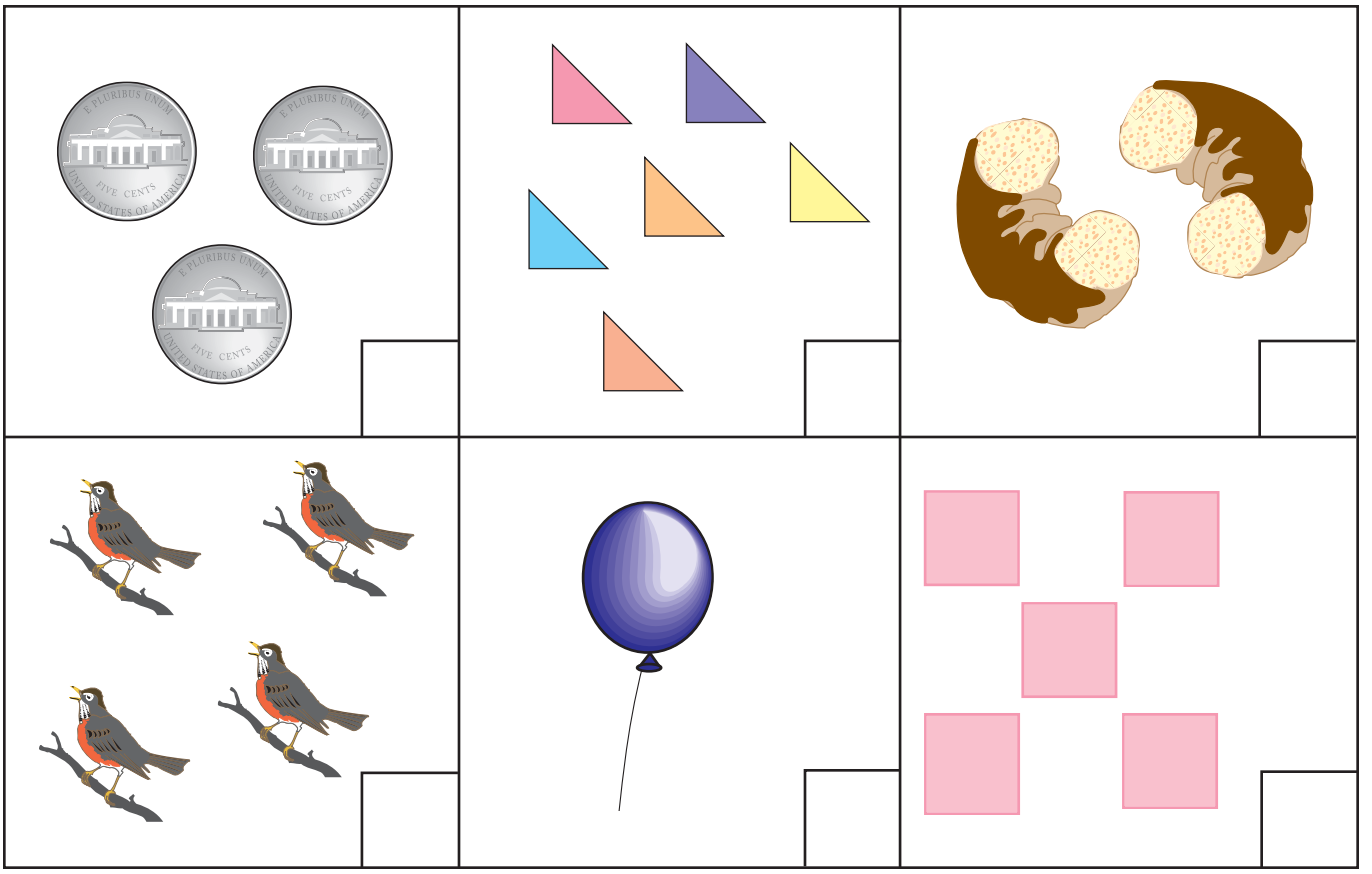

Count the objects in each set. Write the number in the box.

6 **Write the missing numbers by 1's.**

22	23	___	___	___	27	___
29	___	31	___	___	34	___
36	___	38	___	___	41	___
43	___	45	___	___	48	___